Problem 4.3

In the linkage shown below, locate all of the instant centers.

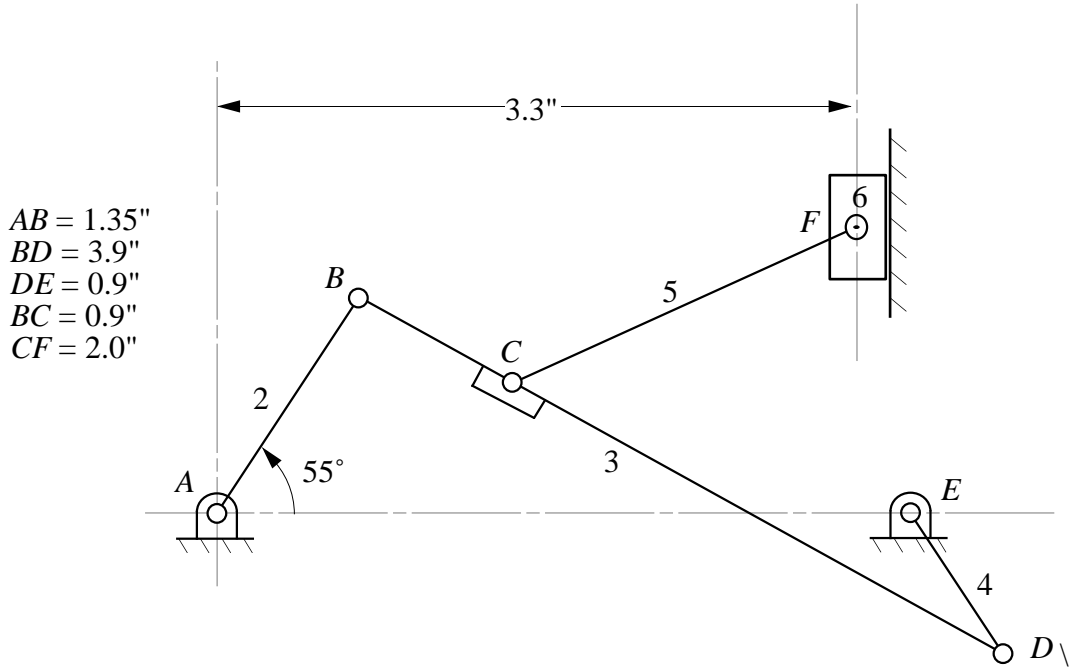

Solution

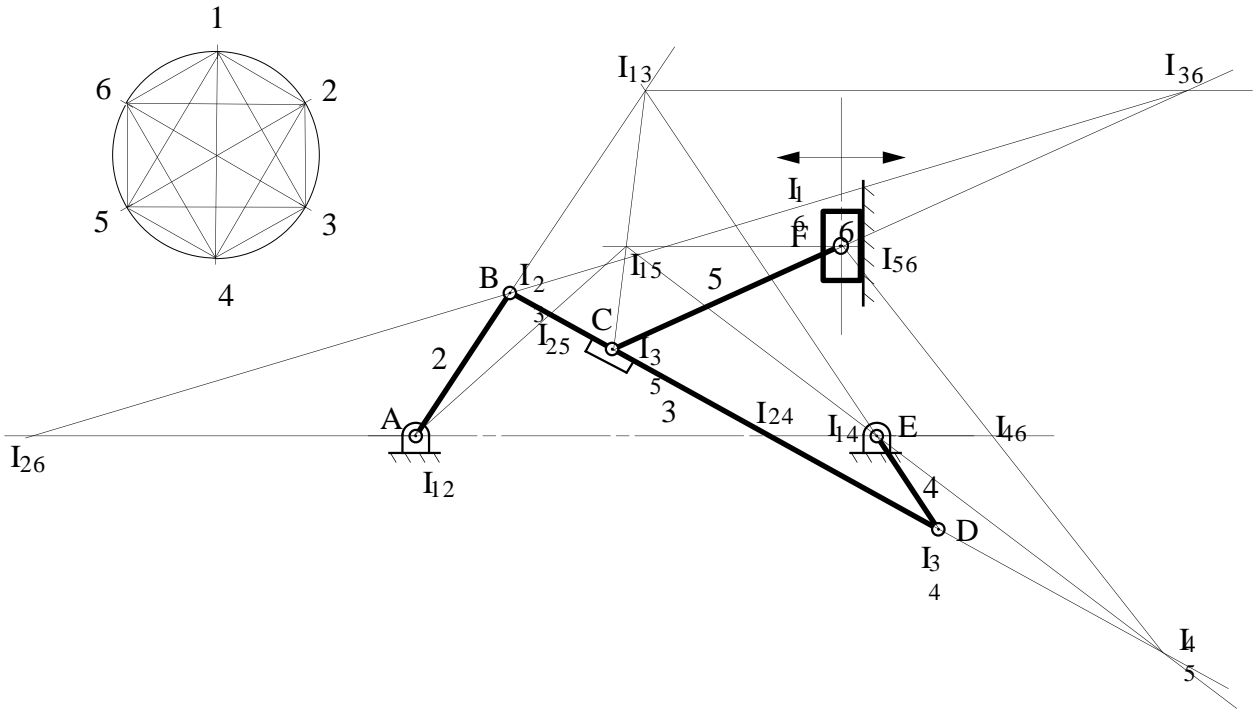

Problem 4.4

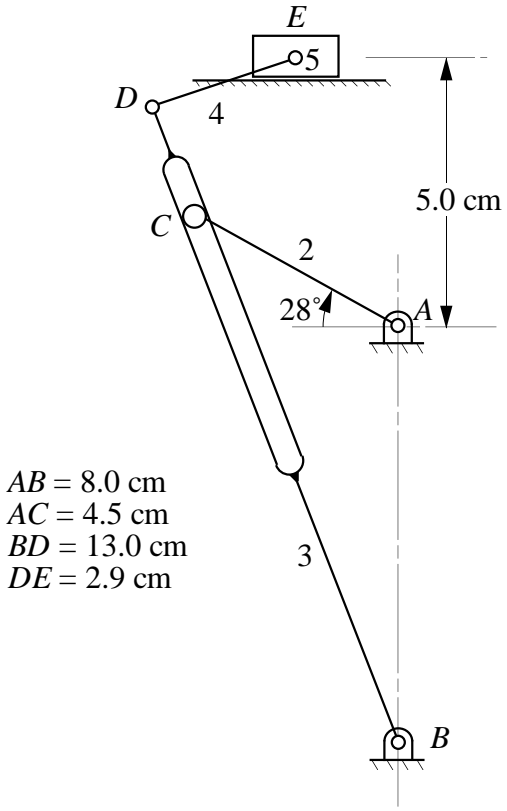

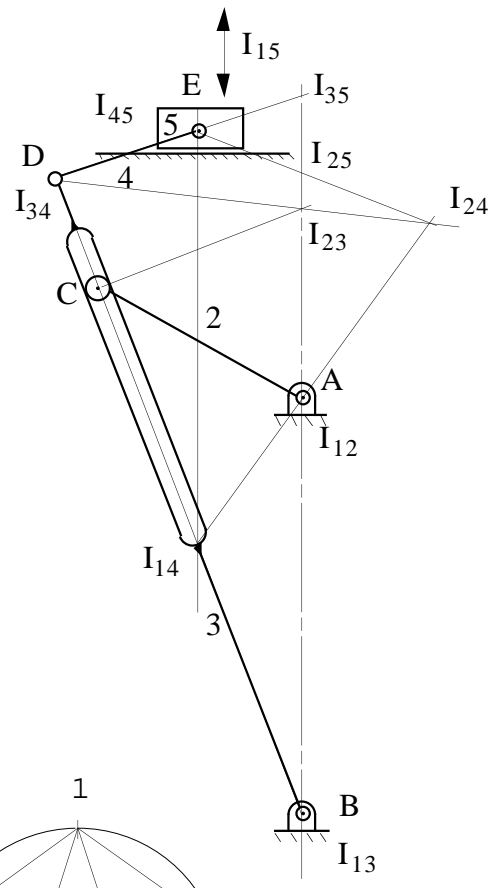

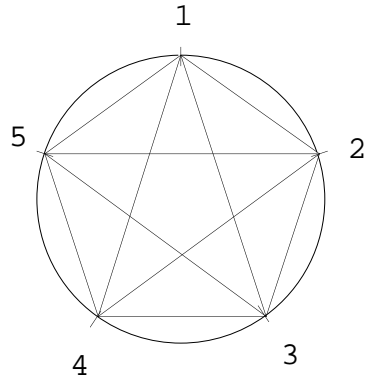

Find all of the instant centers of velocity for the mechanism shown below.

STUDENTS-HUB.com Uploaded By: anonymous

$AB = 8.0$ cm
$AC = 4.5$ cm
$BD = 13.0$ cm
$DE = 2.9$ cm

Solution

STUDENTS-HUB.com Uploaded By: anonymous

Problem 4.5

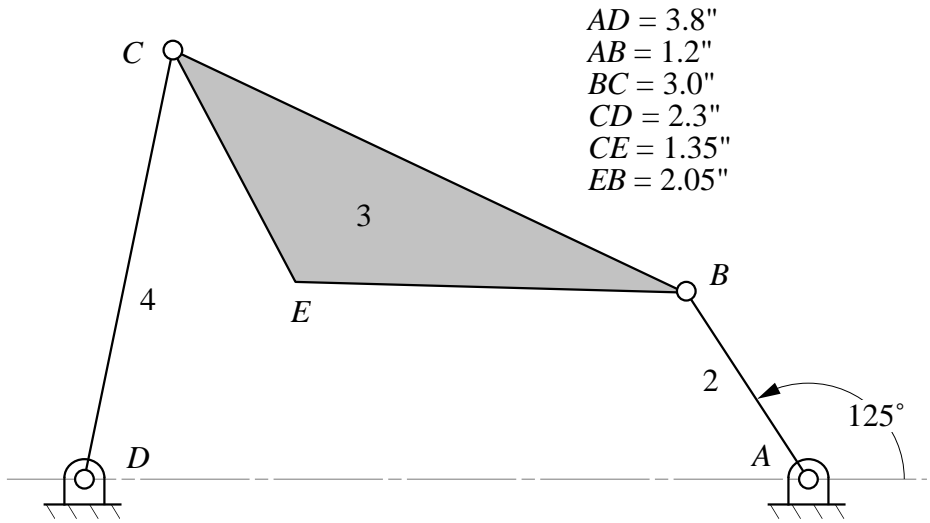

Locate all of the instant centers in the mechanism shown below. If link 2 is turning CW at the rate of 60 rad/s, determine the linear velocity of points *C* and E using instant centers.

Velocity Analysis

The two points of interest are on link 3. To find the angular velocity of link 3, use I_{13} and I_{23}. Then

$$^1\boldsymbol{v}_{I23} = {}^1\boldsymbol{\omega}_2 \times r_{23/I12} = {}^1\boldsymbol{\omega}_3 \times r_{23/I13}$$

Therefore,

$$|{}^1\boldsymbol{\omega}_3| = |{}^1\boldsymbol{\omega}_2| \frac{|r_{I23/I12}|}{|r_{I23/I13}|} = 60\,\frac{1.2}{4.07} = 17.7 \text{ rad/s}$$

Because the instant center I_{23} lies between I_{12} and I_{13}, ${}^1\boldsymbol{\omega}_3$ is in the opposite direction of ${}^1\boldsymbol{\omega}_2$. Therefore, ${}^1\boldsymbol{\omega}_3$ is counterclockwise.

Then,

$$^1\boldsymbol{v}_{C3} = {}^1\boldsymbol{\omega}_3 \times r_{C/I13} \Rightarrow |{}^1\boldsymbol{v}_{C3}| = |{}^1\boldsymbol{\omega}_3||r_{C/I13}| = 17.7 \cdot 2.11 = 37.3 \text{ in/s}$$

and

$$^1\boldsymbol{v}_{E3} = {}^1\boldsymbol{\omega}_3 \times r_{E/I13} \Rightarrow |{}^1\boldsymbol{v}_{E3}| = |{}^1\boldsymbol{\omega}_3||r_{E/I13}| = 17.7 \cdot 3.25 = 57.5 \text{ in/s}$$

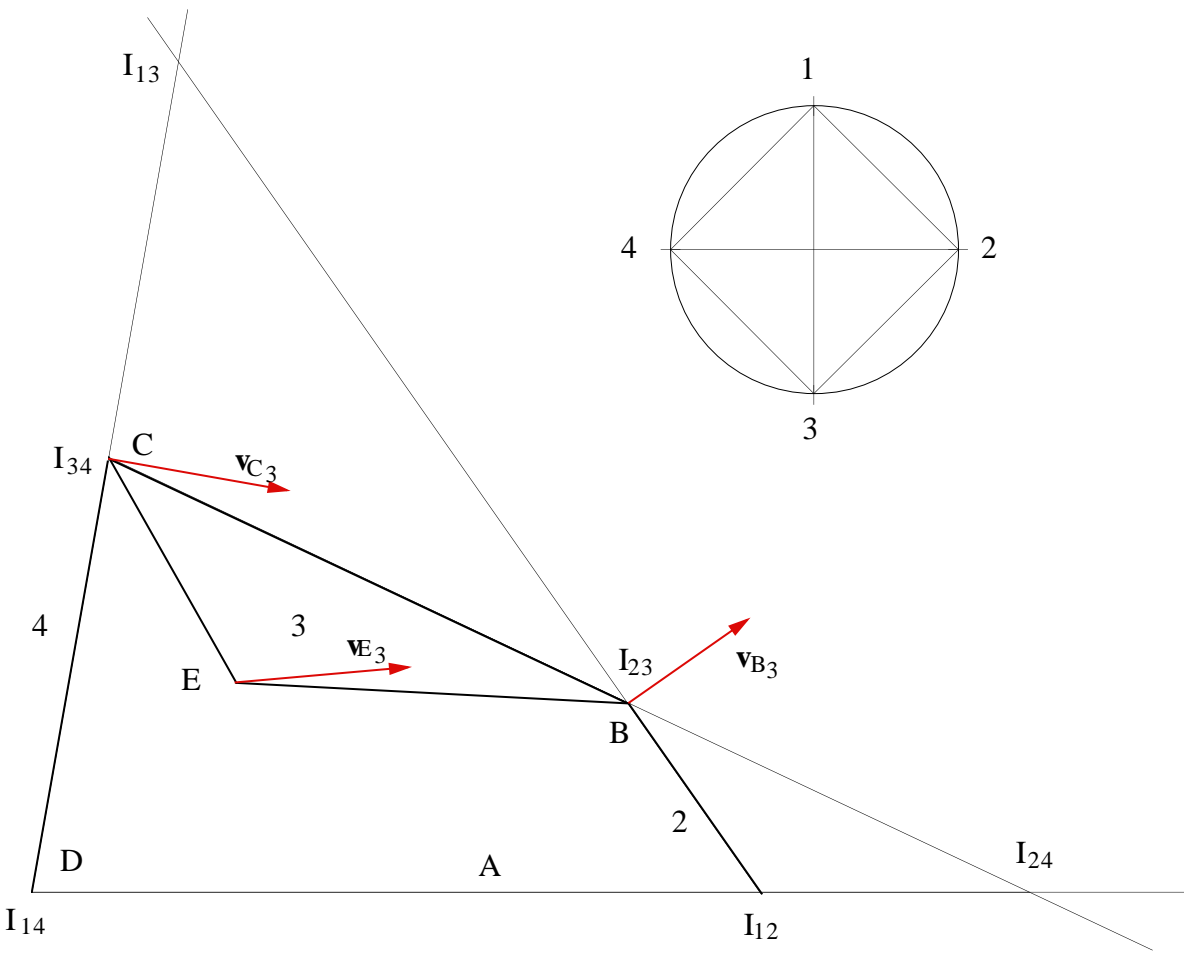

The directions for the velocity vectors are shown in the drawing.

STUDENTS-HUB.com Uploaded By: anonymous

STUDENTS-HUB.com Uploaded By: anonymous

Problem 4.6

Locate all of the instant centers in the mechanism shown below. If the cam (link 2) is turning CW at the rate of 900 rpm, determine the linear velocity of the follower using instant centers.

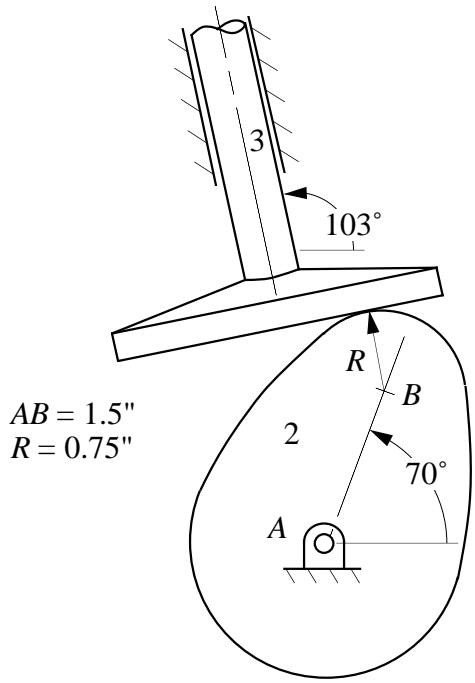

Instant Centers

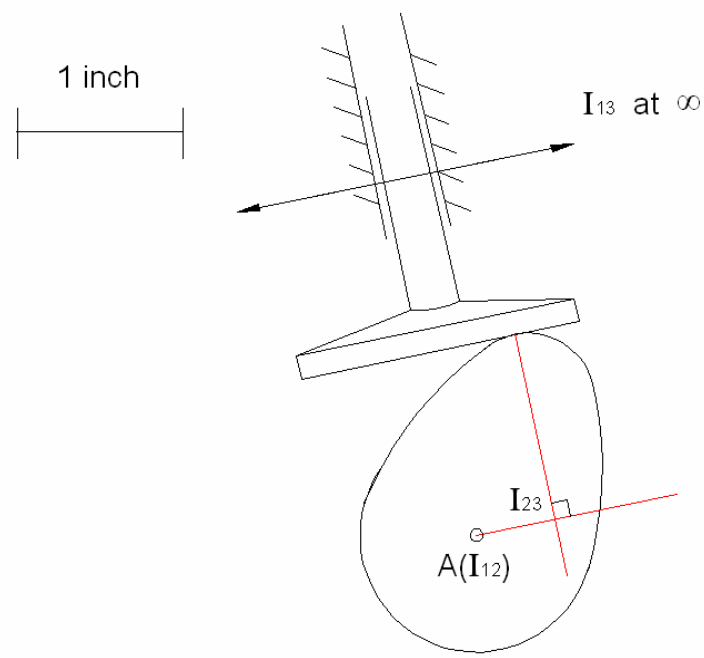

STUDENTS-HUB.com Uploaded By: anonymous

Velocity of the Follower

Convert the angular velocity from "rpm" to "rad/s"

$$^{1}\omega_2 = 900\ rpm = \frac{900(2\pi)}{60\sec} = 94.25\ rad/s \quad CW$$

At the point I_{23} the linear velocity of follower and cam is same.

$$^{1}\mathbf{v}_{I_{23}} = {}^{1}\mathbf{v}_{A_2} + {}^{1}\mathbf{v}_{I_{23}/A_2} = 0 + {}^{1}\omega_2 \times \mathbf{r}_{I_{23}/A} = (94.25\ rad/s)(0.82\,in) = 77.285\ in/s \quad Down$$

Problem 4.7

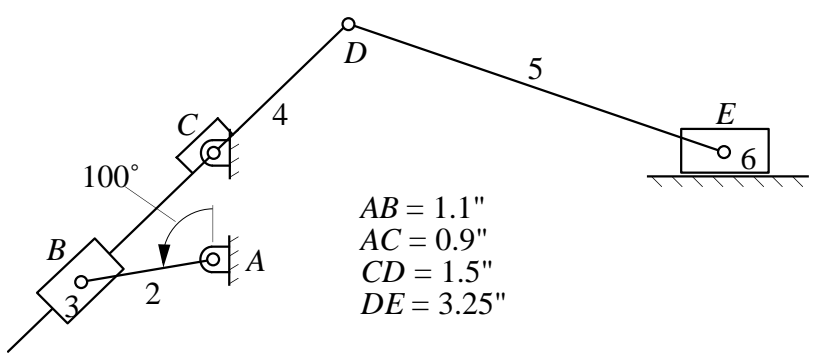

Locate all of the instant centers in the mechanism shown below. If link 2 is turning CW at the rate of 36 rad/s, determine the linear velocity of point B_4 by use of instant centers. Determine the angular velocity of link 4 in rad/s and indicate the direction. Points C and E have the same vertical coordinate, and points A and C have the same horizontal coordinate.

Solution:

Find all instant centers and linear velocity of point B_2.

$$^{1}\mathbf{v}_{B_2} = {}^{1}\omega_2 \times \mathbf{r}_{B_2/A_2} \Rightarrow |^{1}\mathbf{v}_{B_2}| = |^{1}\omega_2| \cdot |\mathbf{r}_{B_2/A_2}| = 36 \cdot 1.1 = 39.6\ \text{in/s}$$

Using rotating radius method,

STUDENTS-HUB.com Uploaded By: anonymous

$$^{1}\boldsymbol{v}_{B_4} = 32.5 \text{ in / s}$$

To calculate the angular velocity of link 4, we can use the relations between related instant centers.

$$^{1}\omega_2 \times \boldsymbol{r}_{I_{24}/I_{12}} = {}^{1}\omega_4 \times \boldsymbol{r}_{I_{24}/I_{14}}$$

$$|^{1}\omega_4| = |^{1}\omega_2| \cdot \frac{|\boldsymbol{r}_{I_{24}/I_{12}}|}{|\boldsymbol{r}_{I_{24}/I_{14}}|} = 36 \cdot \frac{1.283}{2.186} = 21.1 \; rad / s$$

Therefore,

$$|^{1}\omega_4| = 21.1 \; rad / s \quad CW$$

STUDENTS-HUB.com Uploaded By: anonymous

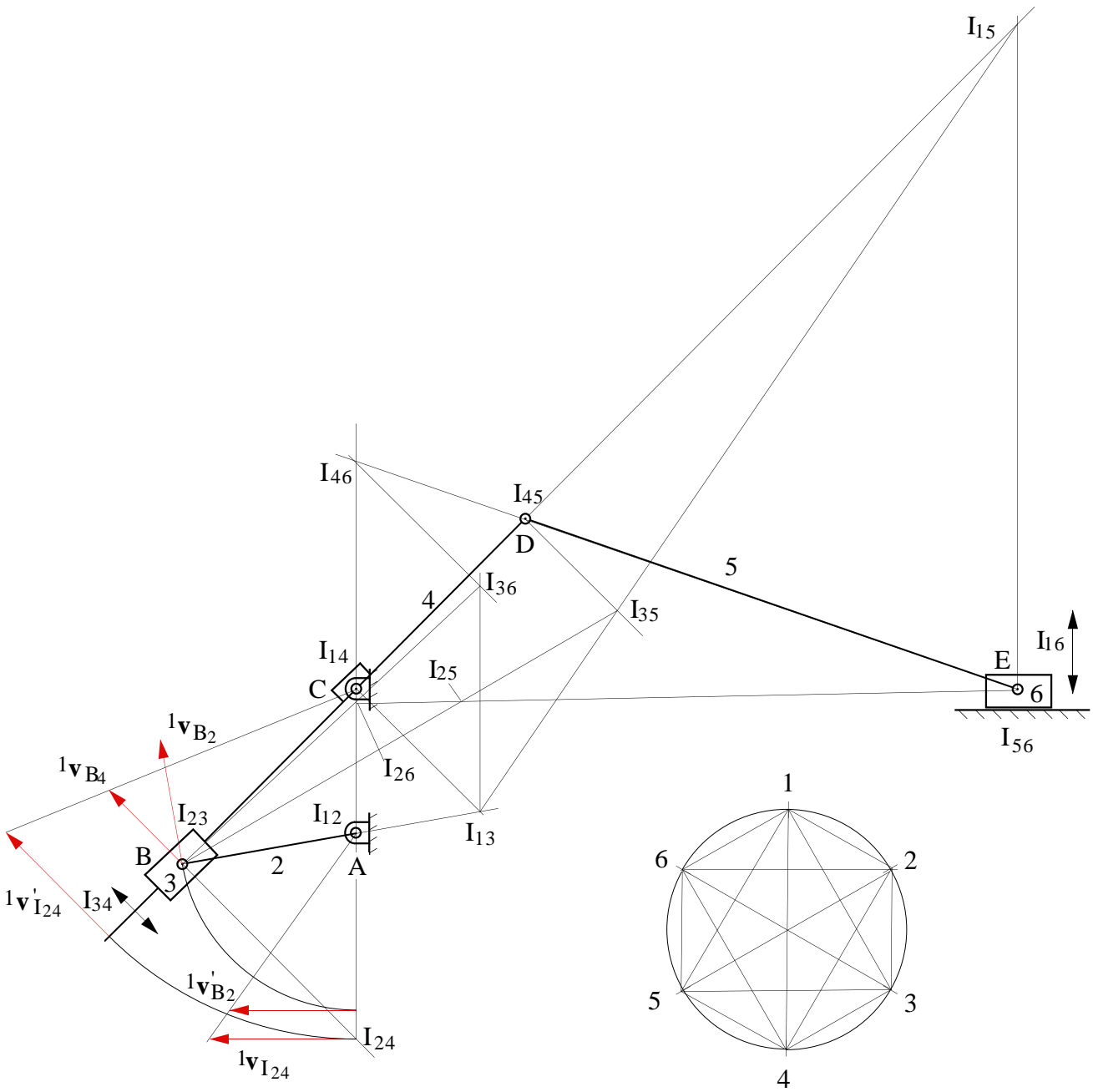

Problem 4.8

Using the instant-center method, find angular velocity of link 6 if link 2 is rotating at 50 rpm CCW.

STUDENTS-HUB.com Uploaded By: anonymous

Problem 4.12

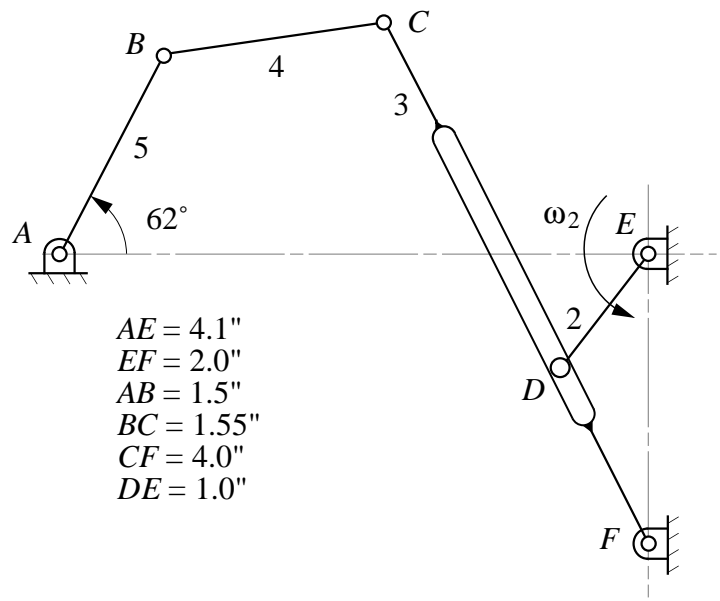

If ω_2 = 5 rad/s CCW, find ω_5 using instant centers.

<u>Solution:</u>

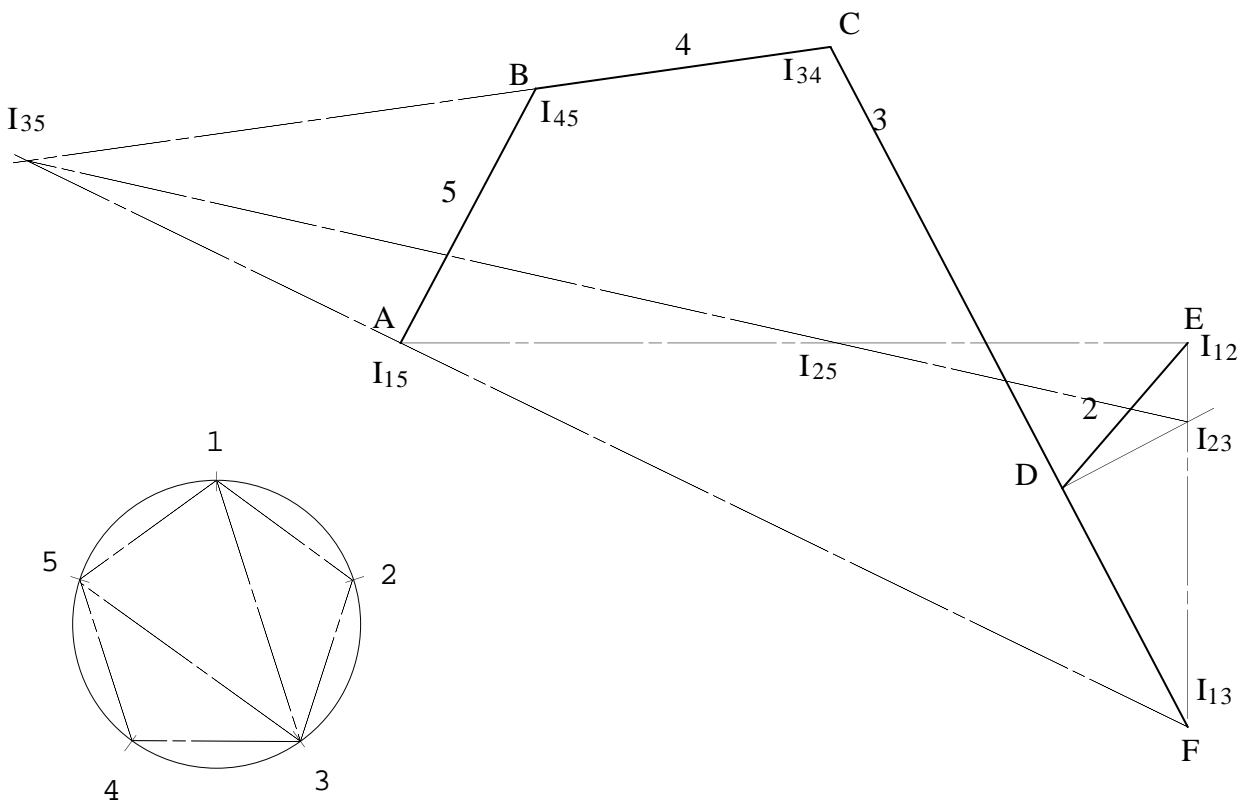

Draw linkage to scale and find necessary instant centers (I_{12}, I_{15}, and I_{25}).

The relationshp between ${}^1\omega_2$ and ${}^1\omega_5$ is

$$ {}^1\omega_2 \times r_{I_{25}/I_{12}} = {}^1\omega_5 \times r_{I_{25}/I_{15}} \qquad (1) $$

Solve Eq. (1) for ${}^1\omega_5$,

$$ |{}^1\omega_5| = |{}^1\omega_2| \cdot \frac{|r_{I_{25}/I_{12}}|}{|r_{I_{25}/I_{15}}|} = 5 \cdot \frac{1.83}{2.27} = 4.03 \text{ rad/s} $$

So,

$$ {}^1\omega_5 = 4.03 \text{ rad/s CW} $$

STUDENTS-HUB.com Uploaded By: anonymous

Problem 4.13

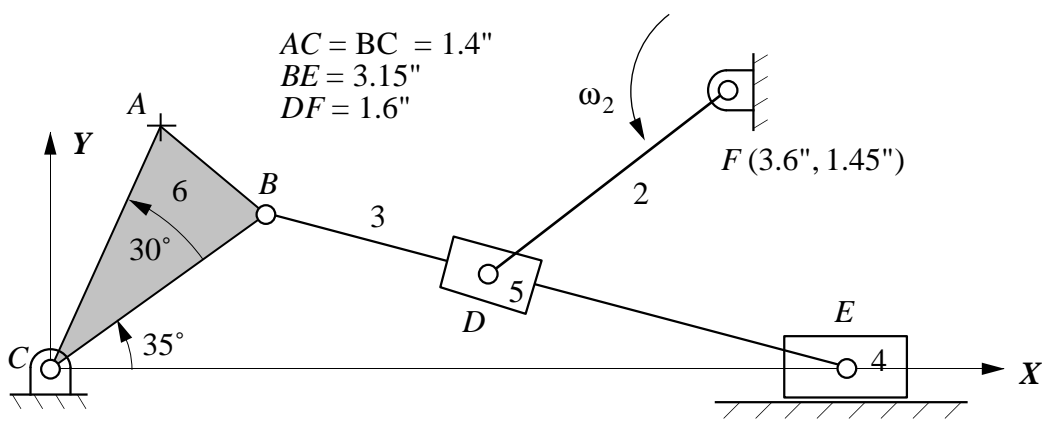

If $\boldsymbol{\omega}_2$ = 1 rad/s CCW, find the velocity of point *A* on link 6 using the instant center method. Show $\boldsymbol{v}_{A6}$ on the drawing.

STUDENTS-HUB.com Uploaded By: anonymous

Solution:

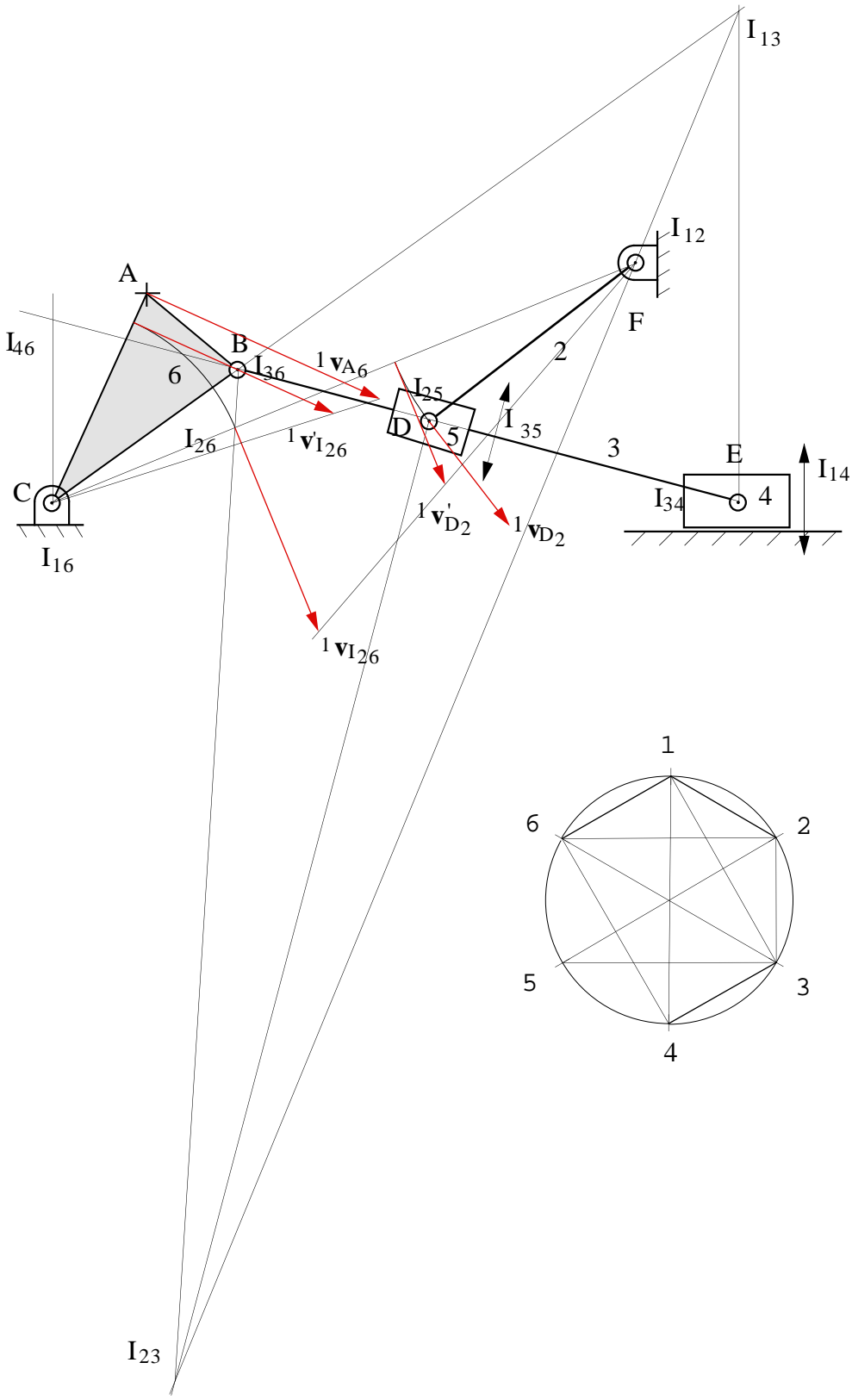

Find necessary instant centers, i.e. I_{12}, I_{16}, and I_{26}, and the velocity of point D as

STUDENTS-HUB.com Uploaded By: anonymous

Problem 4.19

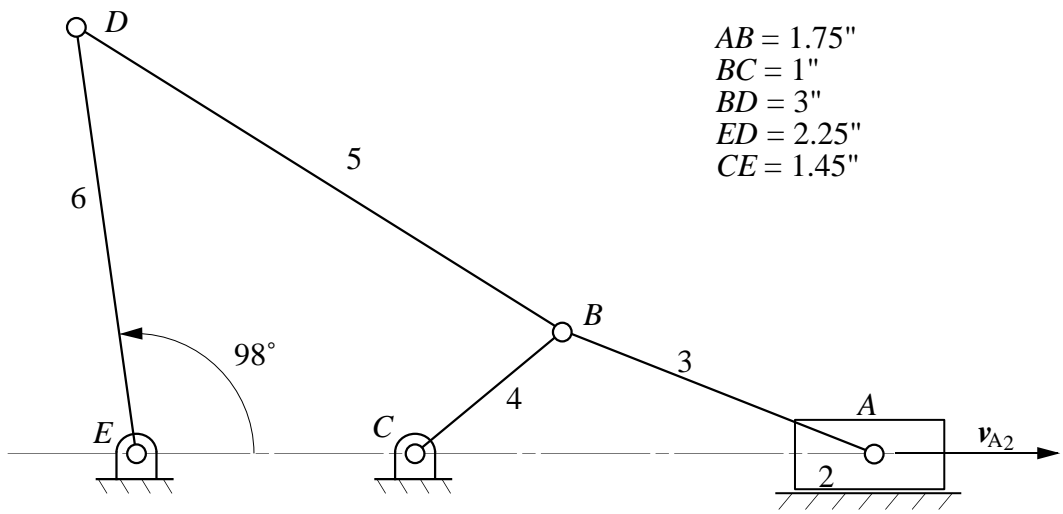

If the velocity of A_2 is 10 in/s to the right, find $\boldsymbol{\omega}_6$ using instant centers.

Solution:

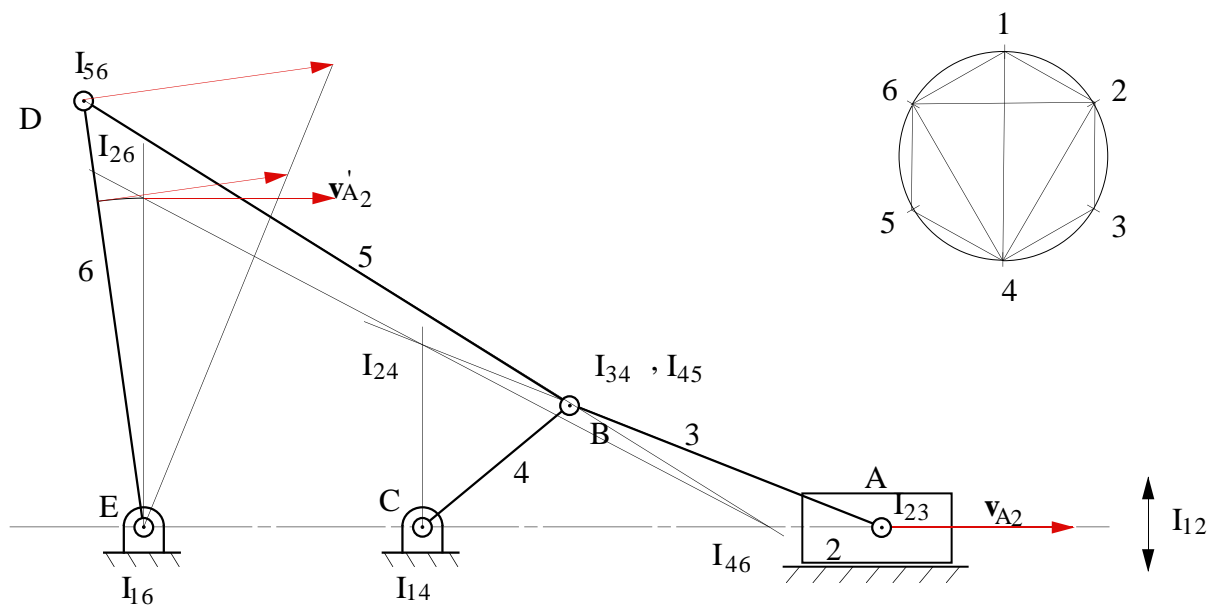

Find necessary instant centers as shown in the sketch above, i.e. I_{12}, I_{16}, and I_{26}. All points in link 2 have the same velocity; therefore,

$$^1\boldsymbol{v}_{A_2} = {}^1\boldsymbol{v}'_{A_2} = {}^1\boldsymbol{v}_{I_{26}}$$

Using the rotating radius method,

$$^1\boldsymbol{v}_{D_6} = {}^1\boldsymbol{v}_{D_6/E_6} = 13.2 \text{ in/s}$$

Now,

$$^1\boldsymbol{v}_{D_6/E_6} = {}^1\boldsymbol{\omega}_6 \times \boldsymbol{r}_{D_6/E_6} \Rightarrow |{}^1\boldsymbol{\omega}_6| = \frac{|{}^1\boldsymbol{v}_{D_6/E_6}|}{|\boldsymbol{r}_{D_6/E_6}|} = \frac{13.2}{2.25} = 5.87 \text{ rad/s}$$

Therefore,

$$|{}^1\boldsymbol{\omega}_6| = 5.87 \text{ rad/s CW}$$

STUDENTS-HUB.com Uploaded By: anonymous

Problem 4.20

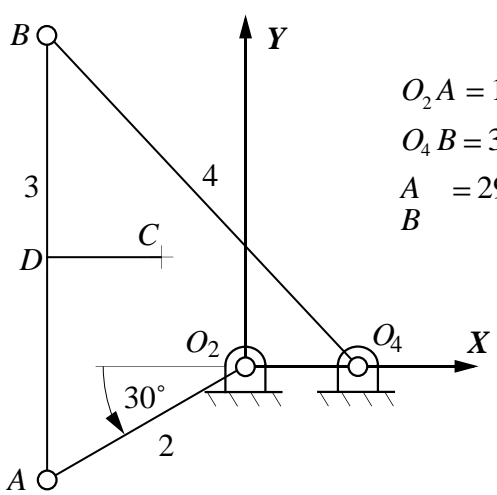

Crank 2 of the push-link mechanism shown in the figure is driven at ω_2 =60 rad/s (CW). Find the velocity of points *B* and *C* and the angular velocity of links 3 and 4 using the instant center method.

$O_2A = 15$ cm

$O_4B = 30.1$ cm

$AB = 29.5$ cm

$BD = 14.75$ cm

$CD = 7.5$ cm

$O_2O_4 = 7.5$ cm

<u>Solution:</u>

Find all instant centers and velocity of point A

$$^1\boldsymbol{v}_{A_2} = {}^1\boldsymbol{\omega}_2 \times \boldsymbol{r}_{A_2/O_2} \Rightarrow |^1\boldsymbol{v}_{A_2}| = |^1\boldsymbol{\omega}_2| \times |\boldsymbol{r}_{A_2/O_2}| = 60 \cdot 0.015 = 0.9\ m/s$$

Using rotating radius method,

$$^1\boldsymbol{v}_{B_3} = 1.15\ \text{m/s}$$

STUDENTS-HUB.com Uploaded By: anonymous