※ Concrete

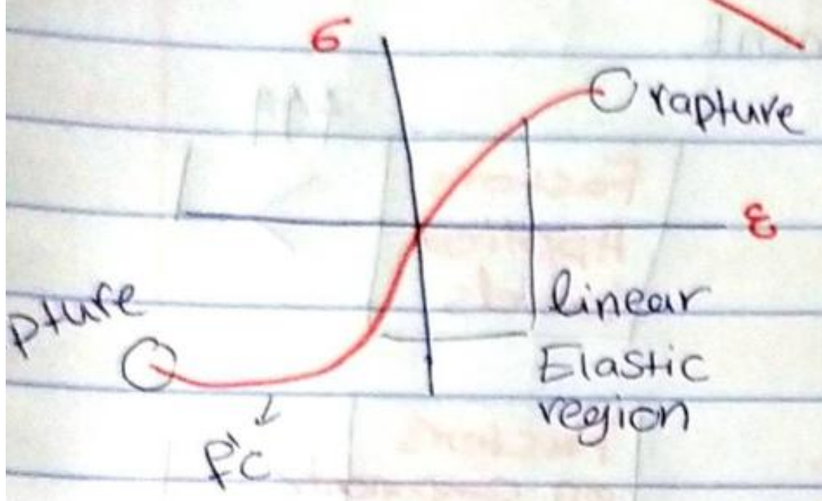

- water
- Gravel + Sand
- cement
- additives

⇒

- high Compression strength
- Normal strength 10-40 MPa
- High strength 40-150 MPa
- Brittle material
- durable

※ Steel → High strength In tension, ductility

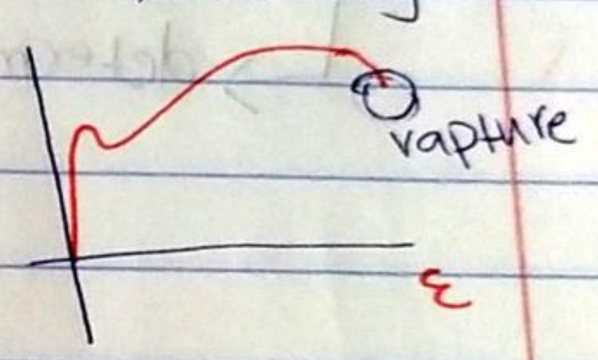

- location of needed steel rainforcment?
  - main Steel (Tension).

- **Design:-** is the process of devising a system and/or a Component to meet desired demand.

- **The system:** Beams, Slabs, Columns
- **The demand:** loads

- Reinforced Concrete design??
  - Geometry of Concrete member
  - Amount and location of Steel reinforcment

※ Design method:-

1.

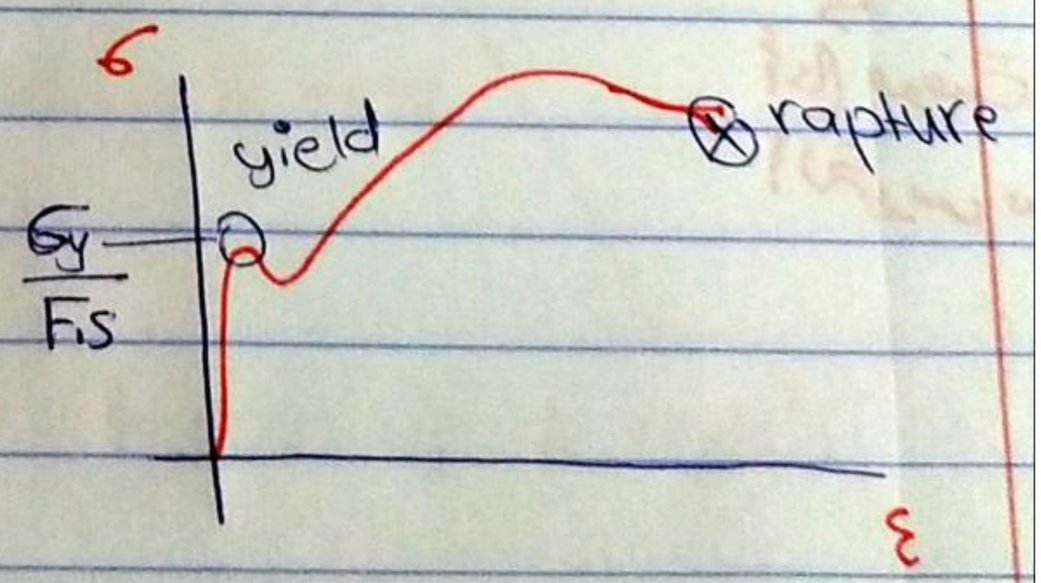

Allowable Stress design (ASD)

Scanned by TapScanner
STUDENTS-HUB.com

[2]

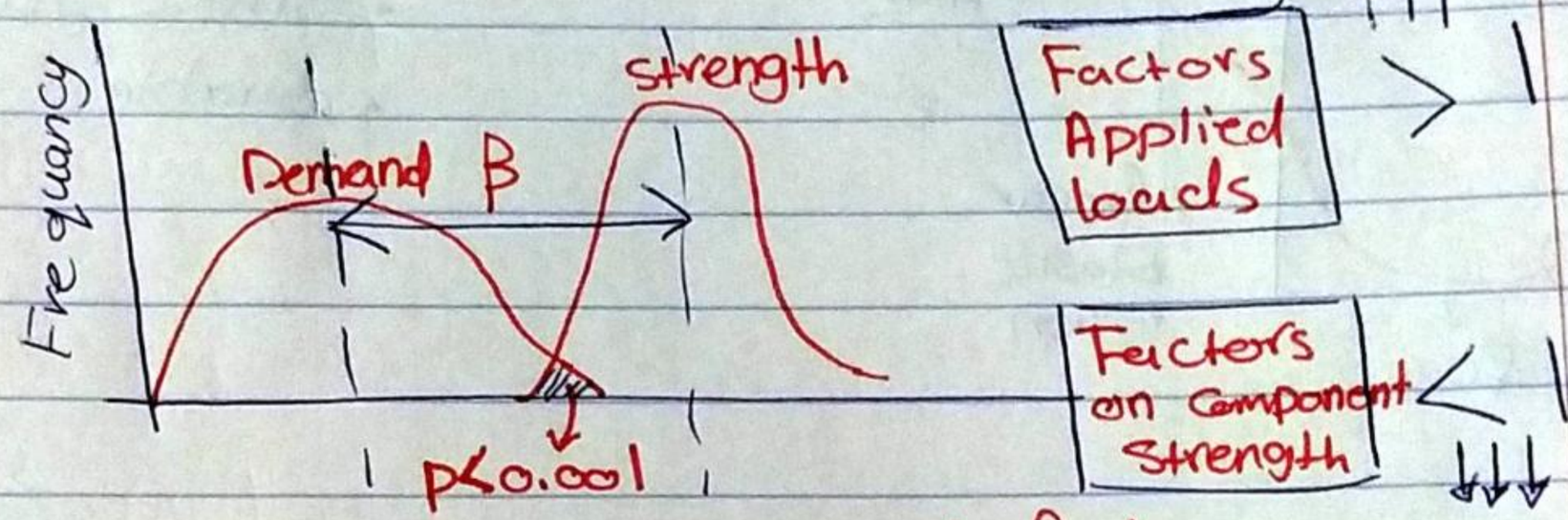

load and resistance factored design (LRFD).

↳ Considers the variability In the applied loads (Internal) and Component.

more than one load applied In variable

↳ propability of faulier

↳ determine frome the Table 5.3.1
- AscE
- AcF

β → تزيد 3 أضعاف
9:27 min

- main load that we use $U = 1.2D + 1.6L$
  D → Dead load, L → Lifeload

- After Structural analysis we get ultimate Internal factors 21.2.1

- Nominal Strength : Statics and Mechanices of mat.

- $\phi M_n \geq M_u$
  M_n ↳ أعلى عزم يتحمله الكمرة سكشن
  M_u ↳ ultimate moment

Scanned by TapScanner
STUDENTS-HUB.com

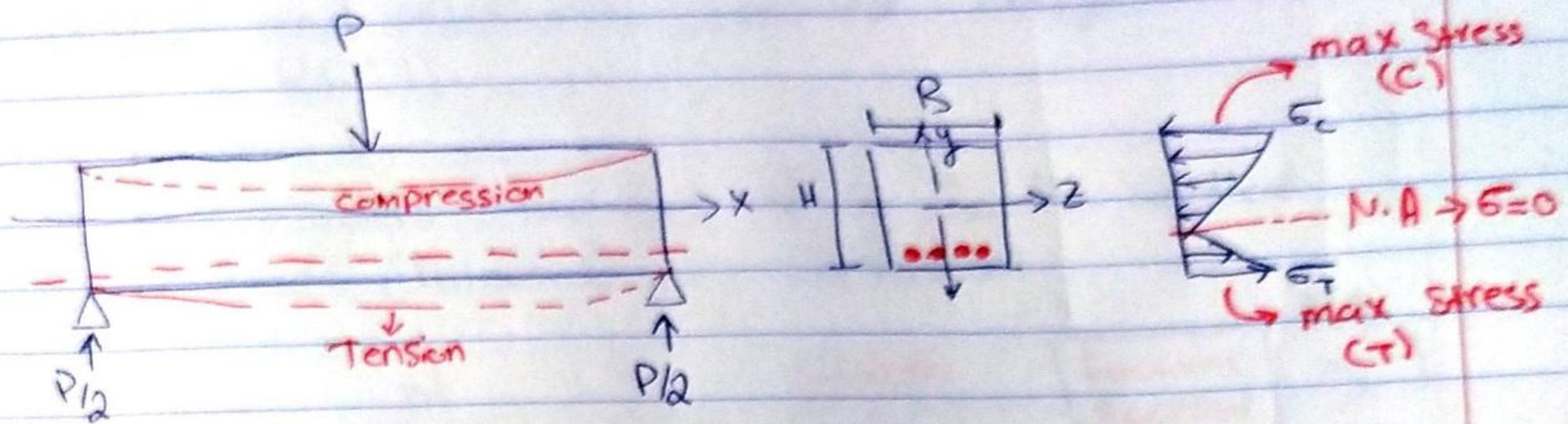

$M_{max} = PL/4$, $V_{max} = P/2$

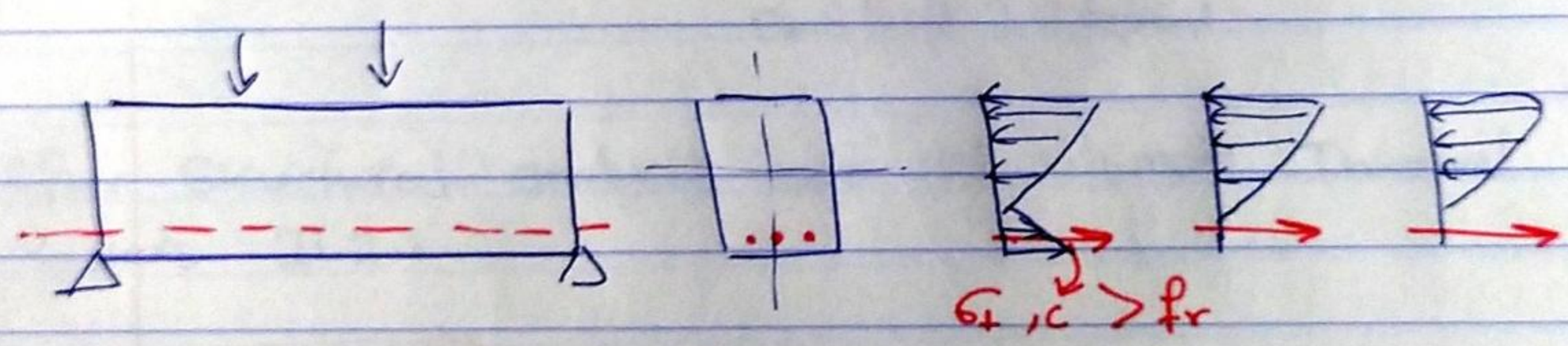

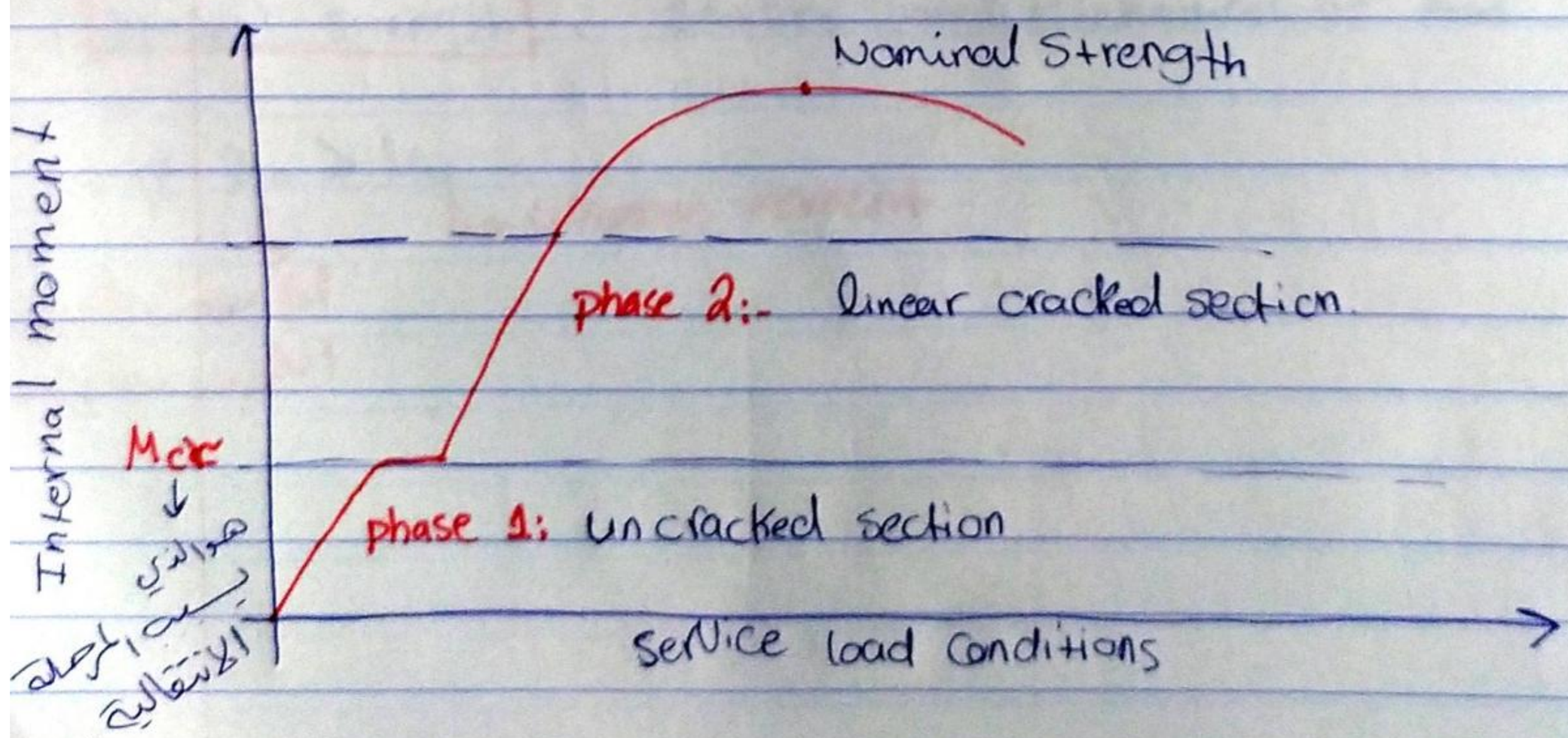

$M \rightarrow$ normal stress

$$\sigma = \frac{My}{I}$$

>>> . M: moment
. y: The far of Point from the N.A
. I: Second moment of Inertia

* max stress at $y = H/2$

Scanned by TapScanner
STUDENTS-HUB.com

* Phase 1:

* Tension < $f_r = 0.62\lambda\sqrt{f_c'}$ → Normal weight = 1

ACT

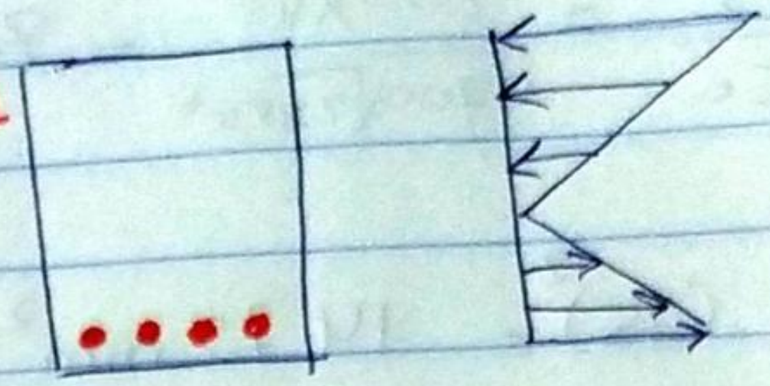

* Transformed using modular ratio (n)

$n = \frac{E_s}{E_c}$ → modulus of elasticity of steel = 200 GPa
→ modulus of elasticity of concrete $E_c = 4700\sqrt{f_c'}$ MPa

* Stress In Concrete ⟹ $\sigma = \frac{My}{I}$

* Stress In Steel ⟹ $f_s = n\,\sigma_c$

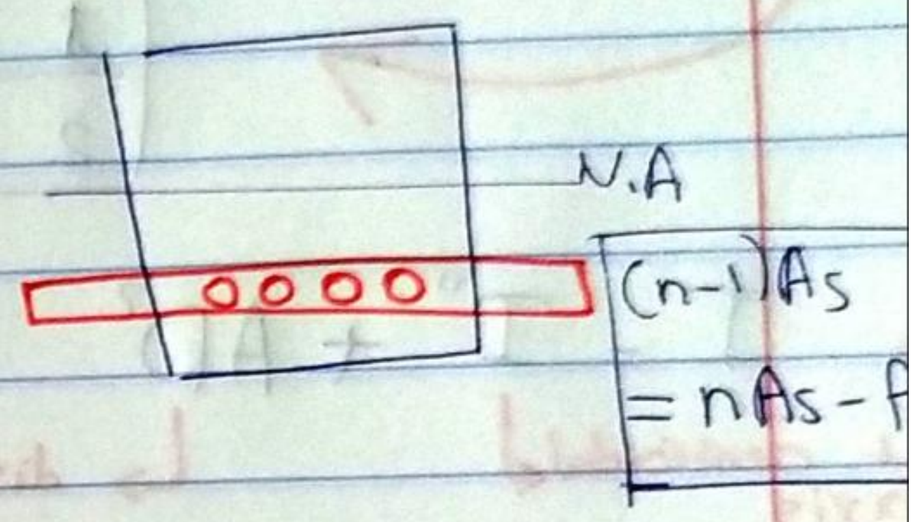

* The cracking moment M_{cr}

$$M_{cr} = \frac{f_r I}{(H - \bar{y})}$$

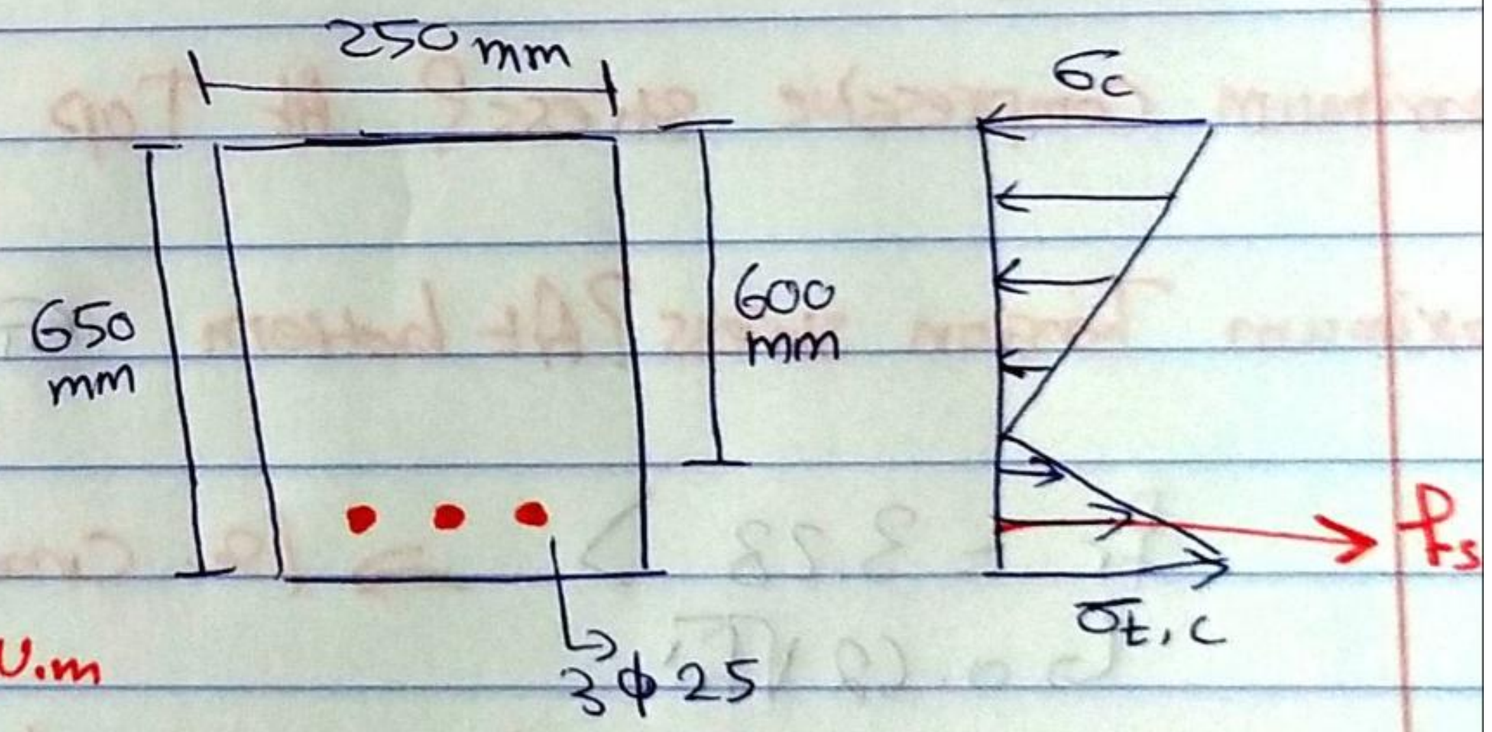

• Example:-

• $f_c' = 28$ MPa
• $F_y = 420$ MPa
• applied positive moment in the Section = 60 KN.m

⟹ Find
• σ_{Tmax}, σ_{Cmax} In concrete?
• M_{max} Before Cracking?

Scanned by TapScanner
STUDENTS-HUB.com

$\rightarrow n = \frac{E_s}{E_c} = \frac{200\times10^6}{4700\sqrt{28\times10^6}} = 8$

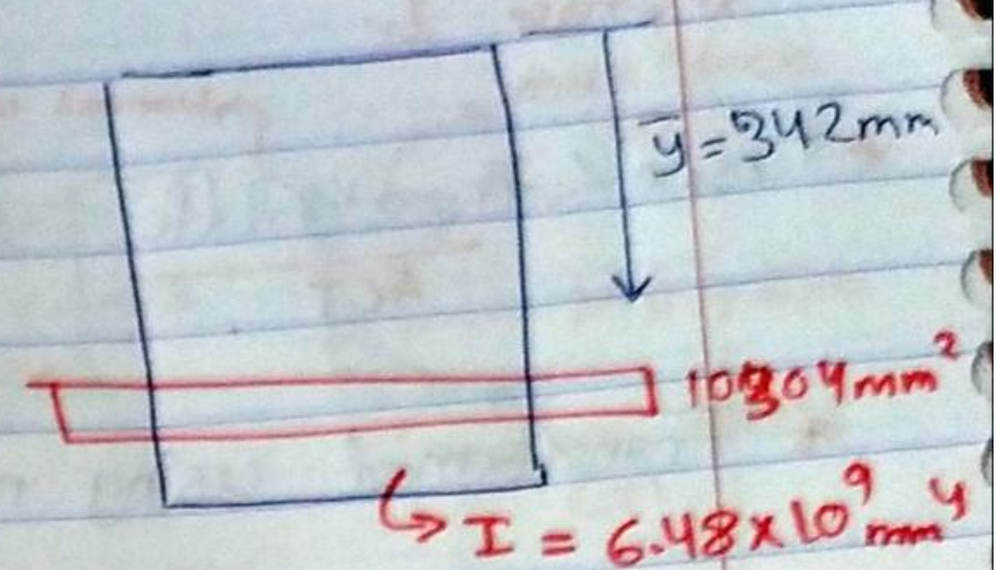

$\rightarrow A_s = 3\frac{\pi}{4}(25)^2 = 1472\ mm^2$

$\rightarrow (n-1)A_s = 10304\ mm^2$

$\rightarrow \bar{y} = \frac{\Sigma A\bar{y}}{\Sigma A} = 342mm$

*	A	$\bar{y}$	$A\bar{y}$
1	250×650	325	--
2	10304	600	--

$\rightarrow I = I'' + AD^2$

I at centroidal axis

↳ distance between the centroid and the axis

*	I''	A	D	AD^2	$I''+AD^2$
1	$\frac{1}{12}(650)^3(250)$		342-325		
2	0		600-342		

لأنه الـ Thickness صغير جداً

* maximum Compressive stress? At Top $\sigma_c = \frac{60\times10^6\times342}{6.48\times10^9} = 3.17\ MPa$

* maximum Tension stress? At bottom $\sigma_T = \frac{60\times10^6\times(650-342)}{6.48\times10^9} = 2.85\ MPa$

$f_r = 3.28 >$ ⇒ No Crack

↳ $0.62\sqrt{f'_c}$

* calculat the stress In the steel bars?

$f_s = n\times\sigma_c = 8\times\frac{60\times10^6\times(600-342)}{6.48\times10^9} = 19.11\ MPa$

* M_{cr} ⟹ $f_r = \frac{My}{I}$

$M_c = \frac{f_r I}{650-342} = 69\ KN.m$

↳ No crack ✓✓

Scanned by TapScanner

STUDENTS-HUB.com